"Education is the passport to the future, for tomorrow belongs to those who prepare it for today".

Dear Students and Parents,

As we embark on the winter vacation, we want to remind you to the importance of continued learning and growth during this time. To ensure that our students remain engaged and academically stimulated, we have assigned winter holiday homework in the form of worksheets for classes I-V. This homework is designed to reinforce concepts learned throughout the year and to prepare students for the upcoming academic term.

Please note the important information about the worksheets:-

- Worksheets are made for the following subjects:-
  - English
  - Hindi
  - Mathematics
  - Science
  - Social studies

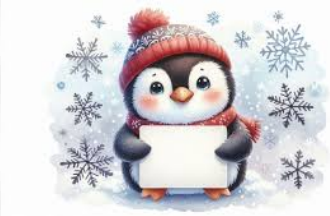

- For IT and GK there are no worksheets. A creative holiday homework is incorporated in the syllabus link.
- A PDF for all the subject worksheets along with the final syllabus is being attached.
- Students need to take the print out of the worksheets.
- Extra A4 sheets can be attached if required.
- They need to get them in a handmade folder to submit to their respective HRT's once the school reopens after the winter break.
- Students are advised to clearly mention their Full name, class and section on their folder.
- Make it as creative as you can as it will be marked for your final term assessment.

"You can make your holidays fun and learning at the same time".

Some fruitful tips

- Look for interesting books and read as much as you can which will help improve your communication skills and vocabulary.
- Develop healthy habits and take good care of your health and hygiene.
- Increase intake of fresh fruits and water to keep hydrated and energetic.
- Use Holiday Homework as an opportunity to spend quality time together.
- Encourage your child to take up a new hobby like cooking, drawing, painting, dancing or playing an instrument.
- Involve kids in household chores.

Parents, your support in encouraging your children to complete their winter homework is invaluable. By working together, we can ensure that our students continue to thrive academically.
Wishing everyone a productive and enjoyable winter break!
Thanks and Regards
Junior Wing

THE ASIAN SCHOOL, DEHRADUN
FINAL TERM SYLLABUS & WINTER HOLIDAY HOMEWORK
CLASS III (2024-25)

Subject	Syllabus
English Literature	Ch- Madhu's Wish Ch-Chanda Mama count the stars Poem Night ● Dictation ● Recitation
English Language	● Conjunctions ● Prepositions ● Tenses ● Articles ● Adverbs
Special English	● Comprehension ● Paragraph writing
Hindi Literature	● कविता- एक जादुई पिटारा ● पाठ- किसान की होशियारी ● पाठ- प्रकृति पर्व फूलदेई ● सस्वर कविता पाठ ● श्रुत्रलेख
Hindi Language	● लिंग ● वचन ● विलोम ● पर्यायवाची ● सर्वनाम ● विशेषण ● क्रिया
Special Hindi	● अपठित गद्यांश ● अनुच्छेद लेखन
Math	● Symmetry and Patterns ● Money ● Data Handling ● Fraction ● 4-Digit Numbers ● Addition, Subtraction, Multiplication and Division (Sums and story sums) ● Tables and dodging 2 to 16 ● Mental Math.

Science	Ch. 15- Living and Non-living Ch. 16- Plants: Our Green Friends Ch. 18- Air and Water Ch. 20- Universal Bodies Ch. 12- Taking Charge of Waste (NCERT)
Sst	Ch-8.Festivals Galore Ch-10.Land and Rivers of India Ch-12.Within the Country Ch-13.Symbols of Unity Ch-14.Travel and Communication
IT	Ch- 7 Storytelling With Scratch Ch- 8 Game Building With Kodu Ch- 3 Computer Files and Folders
IT Holiday Homework	Paste the pictures of the icons of any 5 Social Media apps used these days and write their names and dates / years when they were launched. In your opinion which 2 apps help you in your education. Write about the usefulness of those apps in about 4-5 lines each.
GK	Pg20-21 Countries and currencies Pg 34-35 The Human Body Pg 44 Solve the Sequence Pg 48-49 Dance Mania Pg 56-57 Sports and Winners Pg 63 The Simile Puzzle Pg 74-75 Maps and Symbols Extra Information
GK Holiday Homework	On an A4 sheet paste the different traditional dances of India, highlighting their names and origin of each dance style. Make it creative.

THE ASIAN SCHOOL,DEHRADUN

WINTER HOLIDAY HOMEWORK WORKSHEET (2024-25)

NAME- **CLASS-III** **SEC:-** **SUBJECT:ENGLISH**

Q1.

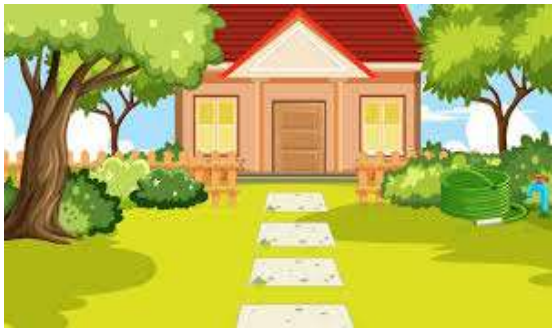

Read the passage and answer the questions:-

Once upon a time, in a small village, there was a beautiful garden behind a cosy house. The garden was filled with bright flowers, green trees and colourful butterflies. Every morning, the sun would shine brightly, and the birds would sing sweet songs.

In the garden, there was a little boy named Sameer. Sameer loved to spend time in the garden. He would water the plants, play with the butterflies and watch the bees buzzing around the flowers. One day, Sameer decided to plant a new tree. He dug a small hole, placed the sapling inside and covered it with soil. Sameer promised to take care of it every day. As the days passed, Sameer noticed that the tree was growing taller and stronger. It had green leaves and soon small fruits began to appear. Sameer was very happy and proud of his little tree. He knew that with care and patience, the garden would always be a special place.

a) Where was the garden located?

_____

_____

b) What did Sameer do in the garden?

_____

_____

c) What did Sameer plant in the garden?

_____

_____

d) What happened to the tree after Sameer took care of it?

_____

_____

e) Give a suitable title to the above passage.

_____

_____

Q2. Replace the bold word(s) with the correct pronoun (I, you, we, they, it, she, or he):

a) **My cousin and her friend** were at the mall.

_____

b) **Peter** is a little sick.

_____

c) Does **your aunt** know what happened?

_____

d) **The door** is locked.

_____

e) **My brother and I** live together.

_____

Q3. Complete the following sentences with a word that is opposite to the one underlined.

a. I'll pick up the **heavy** suitcase and you pick up the …… one.
b. I came **first** in the class in English but …… in geography.
c. My house is **near** the post office – not …… from the library.
d. I keep my room **tidy** whereas my brother's room is always ……
e. Do the exercise at the **top** of page 10 first, then the one at the …… of page 13.

Q4.Fill in the blanks with the appropriate article (a, an, or the).

a. She saw _____ apple on _____ tree.
b. There is _____ elephant in _____ zoo.
c. He wants to be _____ astronaut.
d. I have _____ cat. _____ cat is black.
e. They visited _____ museum yesterday.

Q5.Choose the correct homophones and fill in the blanks.

a. She wants a _____ of paper to write something. (piece, peace)
b. They _____all the chocolate kept in the fridge. (eight, ate)
c. The wind _____ his hair. (blue, blew)
d. His _____ is very intelligent and smart. (sun, son)
e. Siya saw a beautiful _____ in the garden. (flower, flour)

Q6. Circle the adjectives in these sentences.

a. A bright light shines through the window.
b. The small boy is crying.

c. The teacher is scolding the rude girl.

d. I do not like sour lemons.

Q7. Fill the blanks with suitable interjections by choosing from the bracket.

(Ouch , Alas, Hurrah, Wow)

a. _____ her grandmother is no more.
b. _____ I cut my finger.
c. _____ we are going for a vacation.
d. _____ what an excellent shot.

Q8. Underline the verb in each sentence.

a. We live in an apartment .

b. Some children learn very fast.

c. We go for swimming lessons on Sunday.

d. Babies sometimes sleep during the day.

e. My dad buys a newspaper every morning.

Q9.Make sentences of your own with the given words-

a) Happy_____

_____

b) Holiday_____

_____

c) Water_____

_____

d) Winter_____

_____

e) Light_____

_____

THE ASIAN SCHOOL, DEHRADUN

WINTER HOLIDAY HOMEWORK WORKSHEET SESSION 2024-25

CLASS III SUBJECT- HINDI

अपठित गद्यांश

प्रश्न 1. नीचे दिए गए गद्यांश को पढ़कर दिए गए प्रश्नों के उत्तर लिखिए।

एक बार महात्मा बुद्ध भिक्षा माँगने जा रहे थे। रास्ते में उन्हें एक घर दिखाई दिया। घर की मालकिन बहुत झगडालू थी। उन्हें भिक्षा मांगते देख उन्हें अपशब्द कहने लगी, किन्तु महात्मा बुद्ध शान्त स्वभाव से उसकी बातें सुनते रहे उनके शांत चेहरे को देखकर उसका क्रोध दुगना हो गया। जब वह कुछ शान्त हुई तो उन्होंने उस स्त्री से पूछा ''माँ, यदि मैं आपका दिया हुआ भोजन स्वीकार नहीं करूँ तो बताइए, वह भोजन किसके पास रहेगा?'' स्त्री बोली, ''मेरा पास रहेगा।'' महात्मा बुद्ध मुस्कुराए और बोले, ''यदि मैं आपके द्वारा बोले गए अपशब्दों को भी आज स्वीकार ना करूँ तो क्या होगा?'' यह सुनकर स्त्री बहुत शर्मिंदा हुई और उसने भगवान बुद्ध से क्षमा माँगी।

क) भगवान बुद्ध कहाँ जा रहे थे?

उ0– _____

ख) भगवान बुद्ध को देखकर झगड़ालू स्त्री ने क्या किया?

उ0– _____

ग) अपशब्द सुनने के बाद भगवान बुद्ध ने उस स्त्री से क्या पूछा?

उ0– _____

घ) 'माफ़ी' का समानार्थी शब्द गद्यांश में से ढूँढकर लिखिए।

उ0– _____

व्यावहारिक व्याकरण

प्रश्न 2. निम्नलिखित शब्दों के विलोम शब्द लिखिए–

क) एक – _____

ख) देशी – _____

ग) पूर्व – _____

घ) उजाला – _____

ड) बहादुर – _____

प्रश्न 3. निम्नलिखित शब्दों के वचन बदलिए–

क) राखी – _____

ख) मिठाई – _____

ग) रोटी – _____

घ) सब्जियाँ – _____

ड) बंदूक – _____

प्रश्न 4. निम्नलिखित शब्दों के लिंग बदलिए–

क) घोड़ा – _____

ख) बकरा – _____

ग) नाई – _____

घ) धोबी – _____

ड) बंदर – _____

प्रश्न 5. निम्नलिखित शब्दों के दो– दो पर्यायवाची शब्द लिखिए–

क) हाथी – _____ _____

ख) चन्द्रमा – _____ _____

ग) पानी – _____ _____

घ) पृथ्वी– _____ _____

प्रश्न 6. दिए गए वाक्यों में सर्वनाम शब्दों को रेखांकित कीजिए–

क) माताजी आप कहाँ जा रही हैं?

ख) सीमा ने कहा, ''मैंने अपना काम पूरा कर लिया है।''

ग) बाहर कोई खड़ा हुआ है।

घ) अरे! देखो कौन आया है?

प्रश्न 7. उचित क्रिया शब्द से वाक्य को पूरा कीजिए–

क) मोर .....रहा हैं।

ख) तितली .....रही है।

ग) अभय चित्र .....रहा है।

घ) श्याम मैदान में .....रहा है।

THE ASIAN SCHOOL,DEHRADUN

WINTER HOLIDAY HOMEWORK WORKSHEET (2024-25)

NAME- **CLASS-III** **SEC:-** **SUBJECT:MATHEMATICS**

Q1. Mental math

1) Write in words, 9080 - _____.
2) What comes before 3600.:_____
3) What comes in between- 7190, _____ , 7192.
4) The place value of 8 in 8429- _____.
5) Form the greatest number using the given digits- 7,9,6,4 - _____.
6) The successor of largest 4-digit number is _____.
7) The predecessor of smallest 4-digit number is _____.
8) Roman numeral for 43 is _____.
9) Hindu Arabic numeral for L is _____.
10) The answer that we get on adding the numbers is called _____.
11) The words used for subtraction are _____ and _____.
12) There are _____ basic roman numerals.
13) 200 more than 420 is _____.
14) 180 less than 500 is _____.
15) The answer that we get on multiplying numbers is called _____.
16) 1 km = _____ m.
17) 2000 ml = _____ L
18) Liquids are measured in _____ and _____.
19) Lengths are measured in _____ and _____.
20) 1 day = 24 hrs, then 2 days = _____ hrs.
21) There are _____ weeks in a year.
22) There are _____ days in an ordinary year.
23) Every _____ year is a leap year.
24) Quarter of an hour = _____ minutes.
25) What will be the time after 1 hour of 4 O'clock. - _____
26) What will be the time before 2 hours of 12 noon.
27) 4 weeks = _____ month.
28) If today is Monday, then tomorrow will be _____ and yesterday was _____.

29) The solid shapes _____ fixed amount of space.

30) There are _____ vertices, _____ edges and _____ faces in a sphere.

31) An _____ is formed where two or more faces meet.

32) A _____ is a set of shapes, letters or numbers that repeat over and over again.

33) A _____ is formed by dividing a whole into a number of equal parts.

34) A fraction has two parts, upper part is _____ and lower part is _____.

Q2) Complete the following:

1) 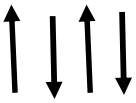 , _____, _____ , _____

2) 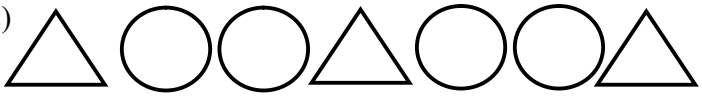 ,_____ , _____, _____

3) 101,102,103, _____, _____, _____.

4) 1000, 900, 800, _____, _____, _____.

Q3)

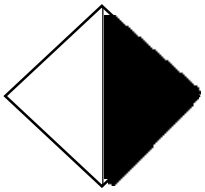

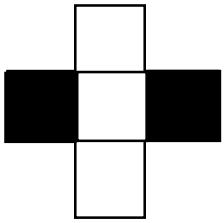

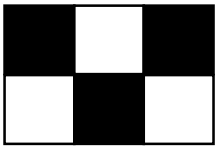

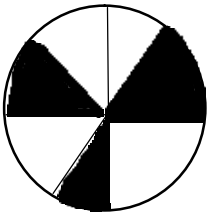

Write the fraction of the shaded part in each picture.

_____ _____ _____ _____

Q4) Solve the following:

a. 8 9 7 5
+ 3 4 2 2
_____
_____

b. 9 9 9 9
+ 6 7 5 4
_____
_____

c. 3 0 0 0
- 1 8 7 6
_____
_____

d. 3 9 7 1
X 2 9
_____
_____

e. 2 4 4 7
X 4 3
_____
_____

f. 5 2 0 9 ÷5 g. 7 8 9 8 ÷4 3

Q5) There has been an increase in count of leopards in India from 2014 to 2018. The 2014 estimates placed the population of leopards at nearly 8000 which has now increased to 12,852.

The largest number of leopards have been estimated in the following places:

Madhya Pradesh	Karnataka	Maharashtra	Gujarat	Tamil Nadu	Chhattisgarh
3421	1783	1690	1395	868	846

Using the above information, answer the following:

1) Find the total number of leopards in Madhya Pradesh and Tamil Nadu.

_____

2) Find the total number of leopards in Karnataka and Maharashtra.

_____

3) Is the total number of leopards in Q1 less than that in Q2?

_____

4) How many more leopards are there in Gujarat than in Chhattisgarh?

_____

5) How many more leopards are there in Madhya Pradesh than in:

a) Karnataka:- _____

b) Maharashtra:-_____

THE ASIAN SCHOOL,DEHRADUN

WINTER HOLIDAY HOMEWORK WORKSHEET (2024-25)

NAME- **CLASS-III** **SEC:-** **SUBJECT-SCIENCE**

Q1. Tick the correct option

a) Air does not have
   i. Water vapour ii.Germs iii.Fixed volume
b) They emit smoke
   i. Plants ii Vehicles iii. Animals
c) It is the main source of water on earth
   i. Oceans ii.Seas iii.Rain
d) It is not a universal body
   i. Earth ii.Building iii. Stars
e) Number of planets in the Solar System
   i. 7 ii.8 iii.9
f) The planet we live on, is
   i. Earth ii.Venus iii.Mars
g) The earth is called a _____ planet
   i. Pink ii. Blue iii.Red

Q2. Give one-word answer

a) Process of conversion of water vapour into water _____
b) Continuous process of movement of water in nature _____
c) It can only be felt and not seen _____
d) Movement of the earth on its own axis _____
e) Big holes on the moon's surface _____
f) Layer of air surrounding the earth _____
g) A pattern formed by stars _____
h) Harmful substances that cause pollution _____

Q3.Give two examples for each

a) Uses of water _____ , _____
b) Diseases caused by water pollution _____ , _____
c) Soluble substances _____ ,_____
d) Insoluble substances _____ , _____
e) Movements of the earth _____,_____

g) planets _____,_____

h) constellations _____,_____

Q4.Define the following

a) evaporation:_____

_____

b) condensation:_____

_____

c) rotation:_____

_____

d) revolution:_____

_____

Q5.

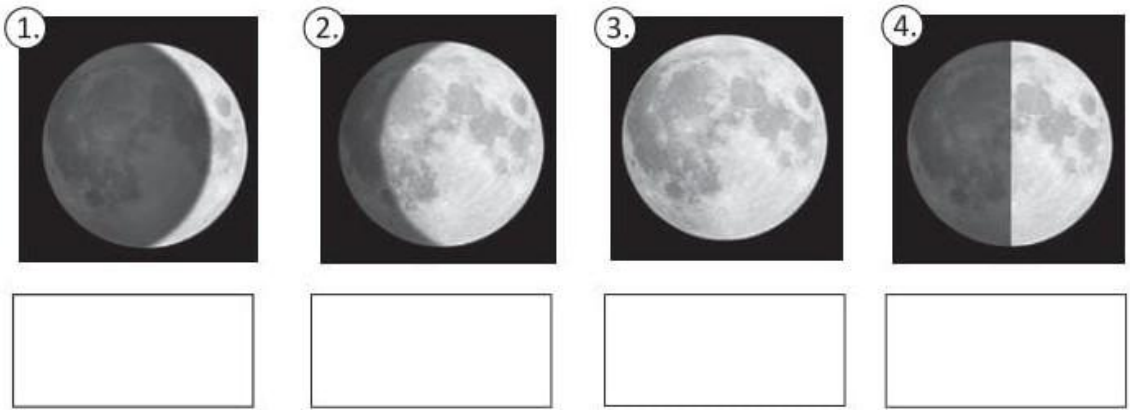

Write the Phases of the moon

Q6.

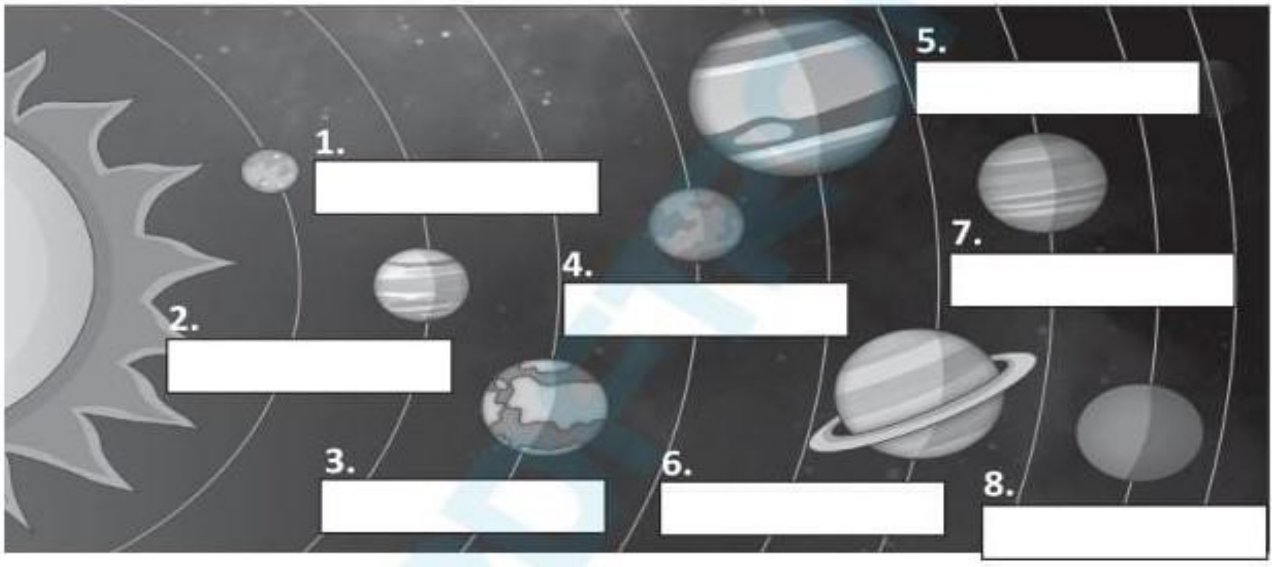

Name the planets of the Solar System

THE ASIAN SCHOOL,DEHRADUN

WINTER HOLIDAY HOMEWORK WORKSHEET (2024-25)

NAME- CLASS-III SEC:- SUBJECT-SST

LAND AND RIVER

Q1. Fill in the blanks

a) India is the _____ largest country in the world.
b) India is divided into two major parts to understand its various landform_____, _____.
c) The Great Himalayas are divided into three parallel ranges, _____, _____, _____.
d) The Northern Plains are called the _____of India.
e) The southern part of India is called _____.
f) A plateau is also called as _____, it is a flat area raised from the surrounding areas.
g) Rivers are very _____ and play a _____role in the environment.
h) Dams are constructed on the _____ that help in_____ electricity.

Q2. Correct the statement and rewrite the sentence.

a) Ganga originates from Yamunotri glacier.

_____.

b) The Southern plains are also called as Indo-Gangetic Plains.

_____.

c) India has 29 states and 07 union territories.

_____.

d) India lies in the continent of Europe.

_____.

e) Island is a piece of land surrounded by water on three sides.

_____.

Q3.

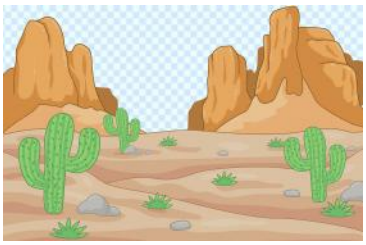

Identify the following pictures and name them.

1._____

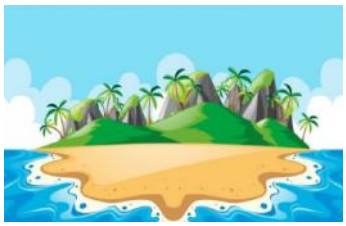

2._____

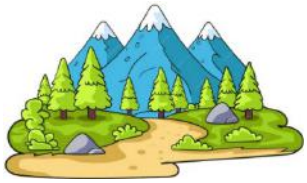

3._____

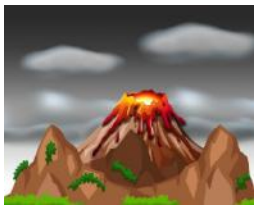

4. _____

Q4. Define the following

a) Peninsula- _____

_____.

b) Plateau- _____

_____.

c) Island - _____

_____.

d) Glacier-_____

_____.

Q5. "Rivers are very useful to us". Name any 06 important rivers of India.

1._____ 2._____

3._____ 4._____

5._____ 6._____

Q6 ***On an A4 sheet –** Draw ,color and name the different 'landforms'**.**

<u>Symbols of Unity</u>

Q7.Fill in the blanks.

a) National symbols _____ the nation.

b) Our national flag is also called _____.

c) The National emblem is taken from the _____ of _____ at Sarnath.

d) Jana-Gana-Mana is our _____ Anthem.

e) _____ composed our national song "_____" in Sanskrit.

f) We must respect and _____our national flag.

g) National Anthem was composed by _____.

h) _____ means ability to move quickly and easily.

Q8. Identify the following 'National Symbols' and write their name –

a. 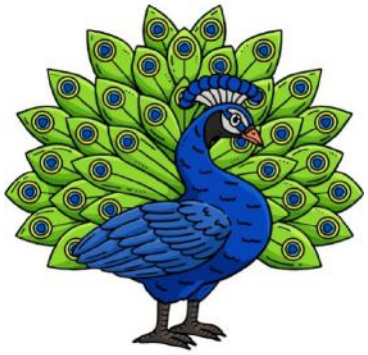

_____

c. 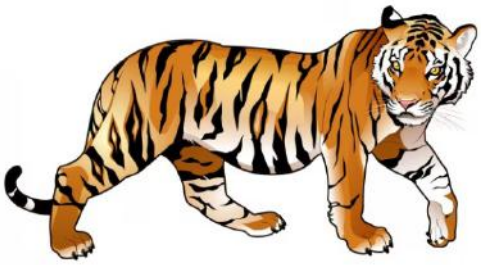

_____

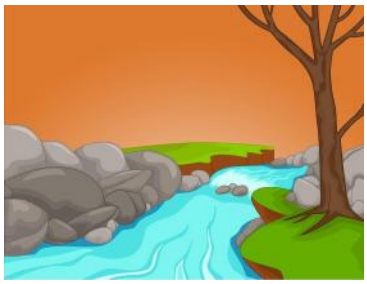

b.

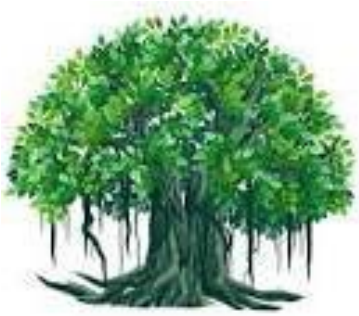

d.

_____ _____

Q9. Write the name of-

1. National Aquatic Animal of India:- _____

2. National Heritage Animal of India:- _____

3. National Reptile of India:- _____

Q10.Write down the Importance of National Symbols.

a) _____.

b) _____.

c) _____.

Q11. Paste the pictures of Following 'NATIONAL SYMBOLS' of India and name them.

1. National Flower

2. National Fruit

_____ _____

3.National Vegetable

4. National Sport

_____ _____